All about the Number...

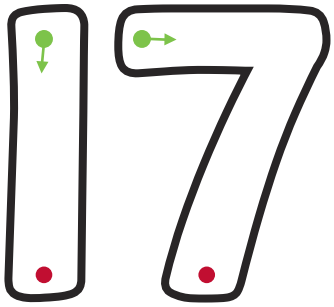

Draw 17 dots on the ten-frames.

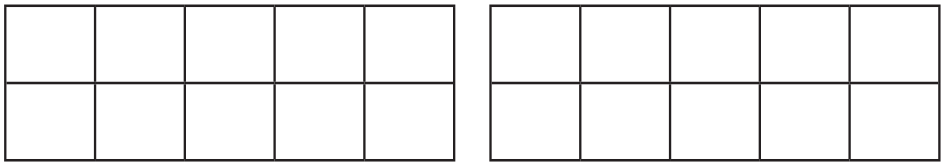

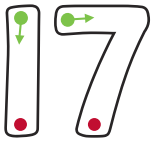

17 17 17 17 17 17 17

Can you draw 17 candles to go on the birthday cake?

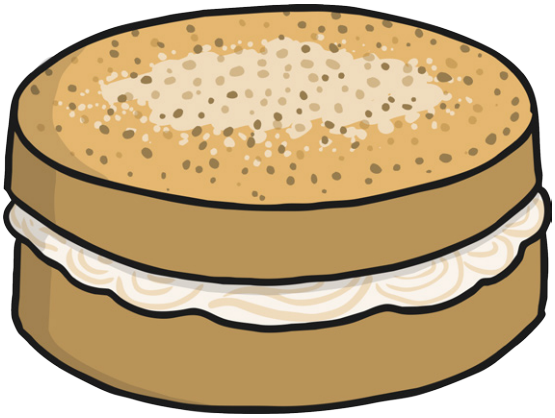

Which sweet jar has 17 sweets? Circle the jar.

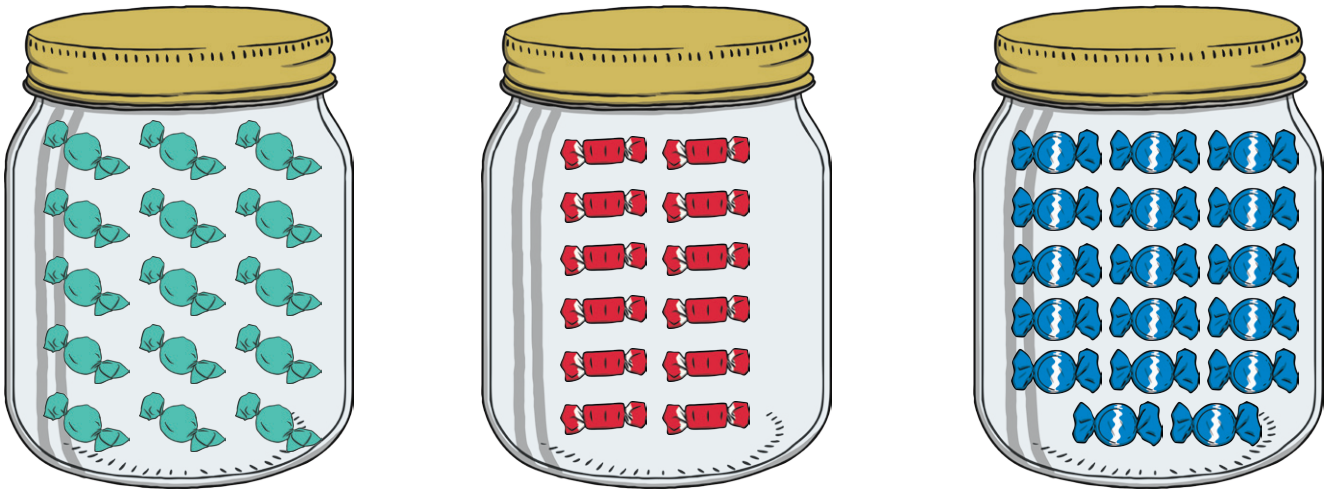